B.E. (Civil), Part-It, 4* SEMESTER FINAL EXAMINATION, April 2010

FULL MARKS: 70 TIME : 3 HOURS

SUBJECT: Structural Analysts **1** (CE **401**)

Use separate answer scripts for each half. All notations and abbreviations used have their usual meanings- Assume reasonable data, if not given.

FIRST Half

Answer Question 1 md any two from the rest

1. Answer any Three from the following 3x3*=9

(i) What is distribution factor and carry over factor?

(ii) Explain modified stiffness factor.

(iii) Write three moment equation mentioning the notations clearly.

(iv) How you will get fixed end moments for support settlement?

(v) How you will find member stiffness factor?

2.

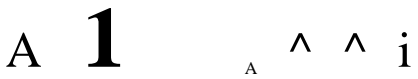

Figure Q2 13

Draw the influence line diagram for shear force and bending moment at section C of the simply supported beam shown in Figure Q2. Assume AB=23m and AC=»m. Hence, find the maximum bending moment at C, if it is subjected to load as shown in (he figure. Also find the absolute maximum bending moment in the beam.

2.

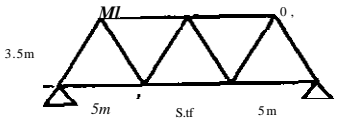

Figure Q3 13

Draw the influence line for forces in member U_iU_2 and UiLi of the truss as shown in Fig. Q3. Also determine the maximum forces in those two members when a load of intensity 8 kN/m and length 5m passes the span.

4.

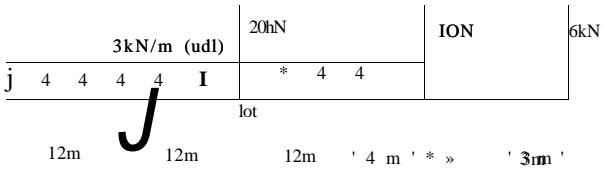

Figure Q4 13

A continuous beam ABCDE is subjected to load as shown in Figure Q3. The rigidities of the spans are also shown in the figure. Find the support moments and draw the bending moment diagram. Apply moment distribution method.

5.

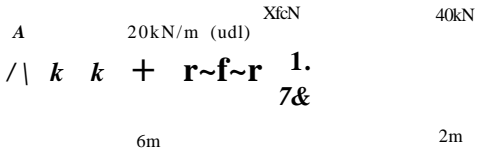

Figure Q5 13

Find the support moments and draw the bending moment diagram of the beam shown in Figure Q5. Apply three moment equation.

SECOND Half

Answer Question 6 and any two from the rest

6. Answer the following (any THREE): 3x3=9

(i) Explain superposition and reciprocal theorem.

(ii) Explain the steps to solve statically indeterminate problems,

(ii) What is virtual work? Explain the principle of virtual work,

(iv) Explain the difference between bending moment diagram and influence line for bending moment at any point,

(v} Explain MUller Breslaue's principle.

7. (a) A propped cantilever beam of span 8 m, is subjected to a uniformly distributed load 20 kN/m. Find the reaction at the propped support and draw the bending moment diagram.

(b) A continuous beam ABC (AB=BC= 4 m) simply supported over A. B and C is subjected to a uniformly distributed load of 25 kN/m throughout its spans. Calculate support reactions and draw bending moment diagram.

6+7=13

8. (a) Explain moment area theorems.

(b) The beam ABC is simply supported on A and B. The overhang portion BC is subjected to a concentrated load of 30 kN. AB=7 m. BC=4 m. Given, E=200 GPa and 1=450 xlO mm^4. Find the slope at B and deflection at C by moment area theorem.

5+8=13

9.

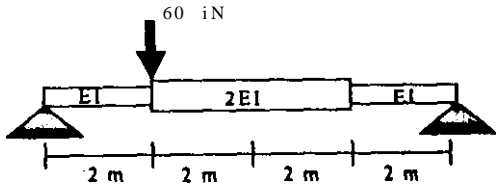

Figure Q9

Find the slope at both the supports and deflections at load point and center for the beam of figure Q9, using conjugate beam method. E=200GPa and 1=250 xlO mm^4

13

10.

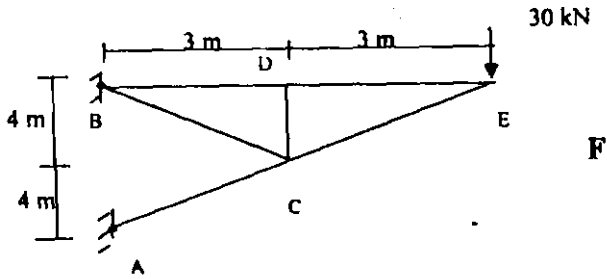

Figure Q10

13

Find the vertical deflection of joint E for the truss of figure Q.10. Area of truss members, A=300 mm^2 and E=200 GPa.